Name: _____

Multiplication Using Arrays

Write two multiplication sentences for each array. The first one has been done for you.

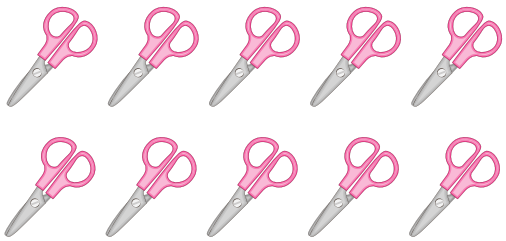

2 x 5 = 10	5 x 2 = 10

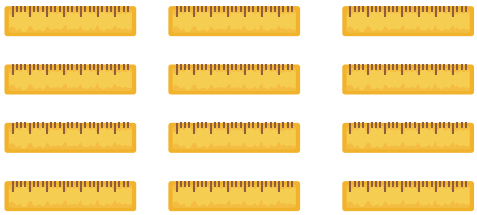

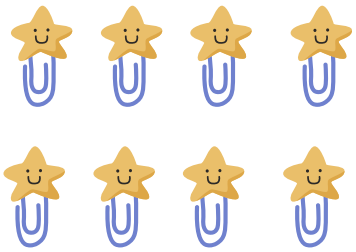

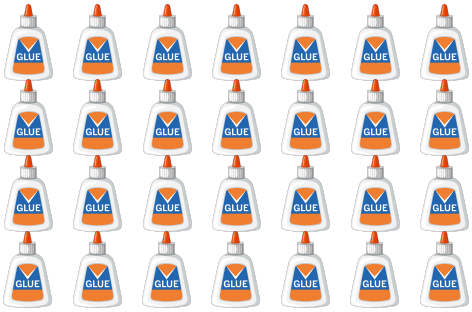

	...

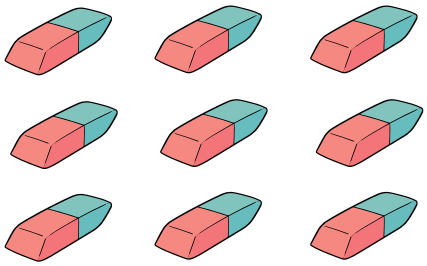

