Name: _____

Forces in Actions

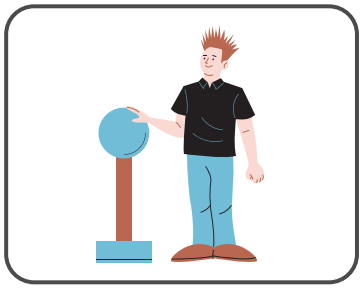

Look at the illustrations below and identify whether the force being exerted is a contact force or a non-contact force.

1.

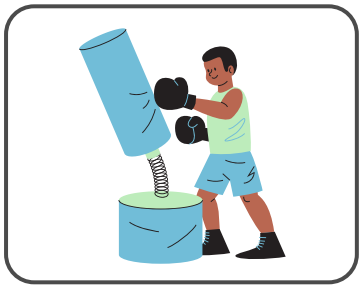

2.

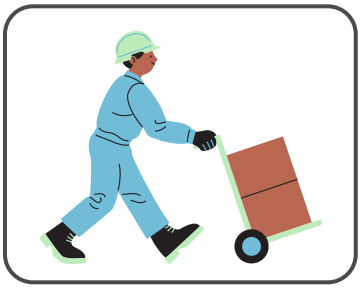

3.

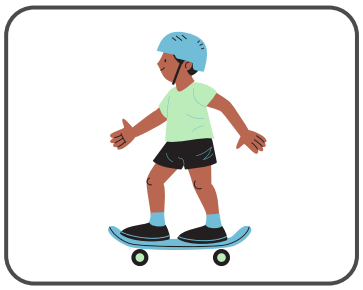

4.

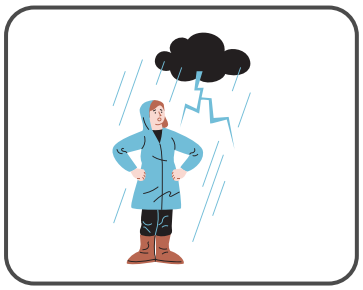

5.

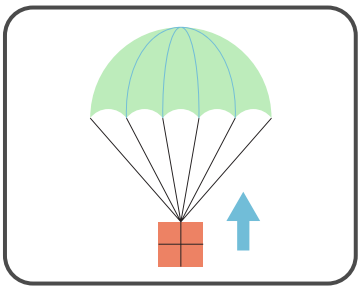

6.

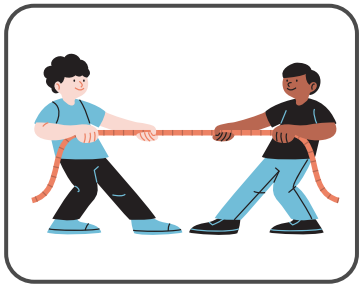

7.

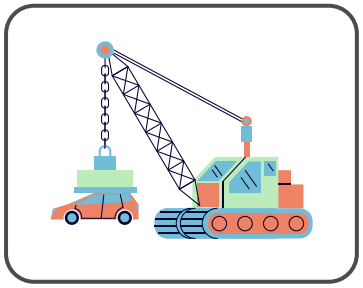

8.

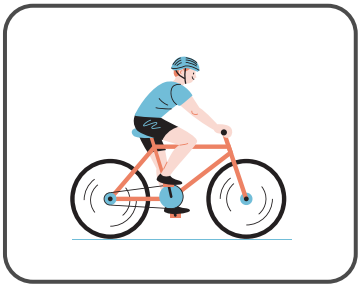

9.