Name: _____

AREA & PERIMETER

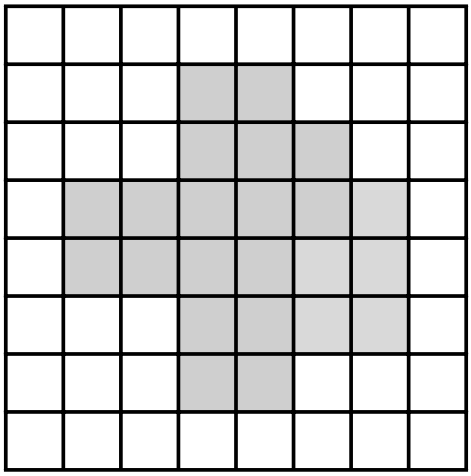

Find the area and perimeter of each figure below.

AREA:

PERIMETER:

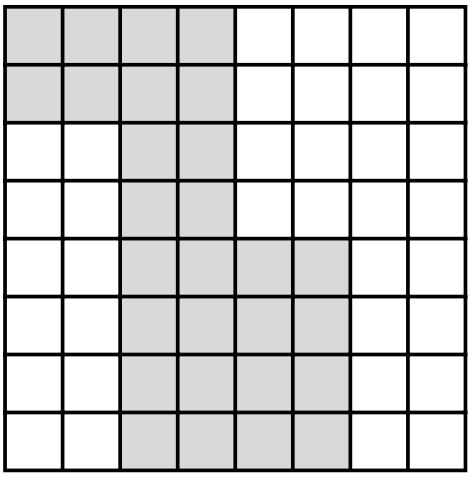

AREA:

PERIMETER:

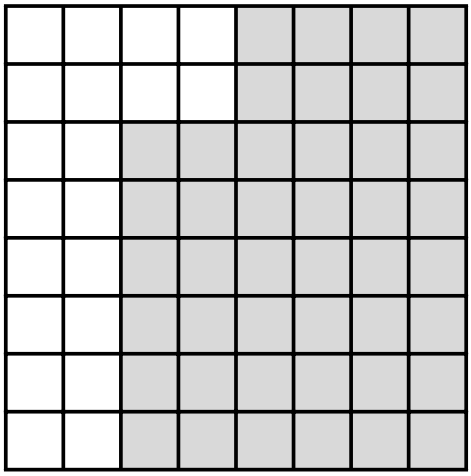

AREA:

PERIMETER:

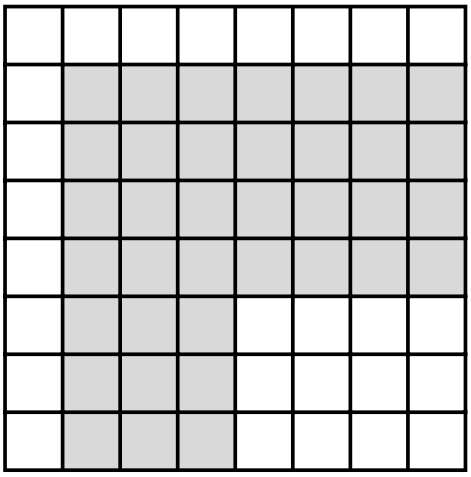

AREA:

PERIMETER: