Name: _____

Fractions

Complete the Table

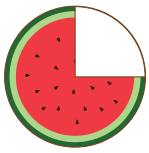	3/4	
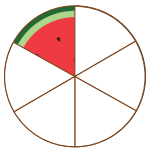		
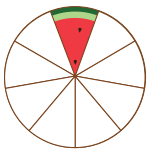		
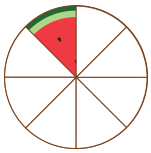	1/8	
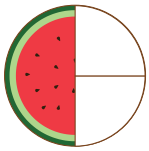		half
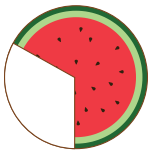	1/3	
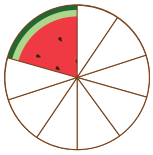		two tenths